Hundreds

1

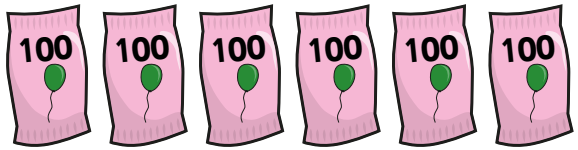

How many balloons are there?

Write your answer in numerals and words.

2

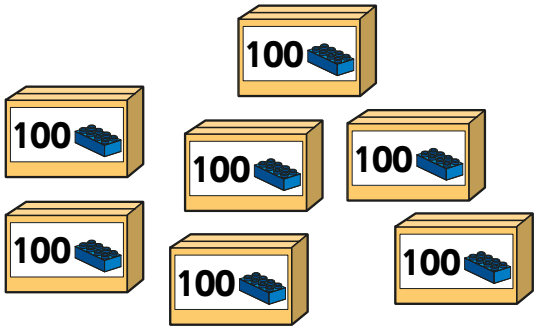

How many bricks are there?

Write your answer in numerals and words.

3

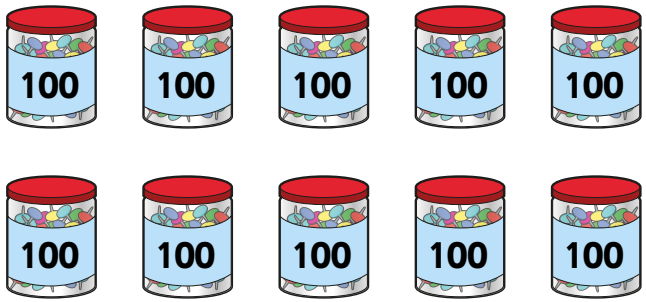

Circle 800 pins.

4 What numbers are represented?

a)

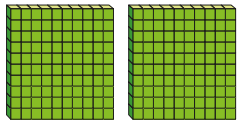

b)

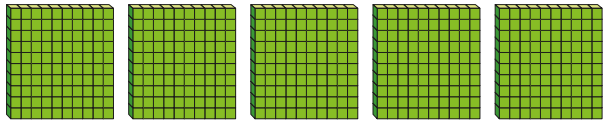

5

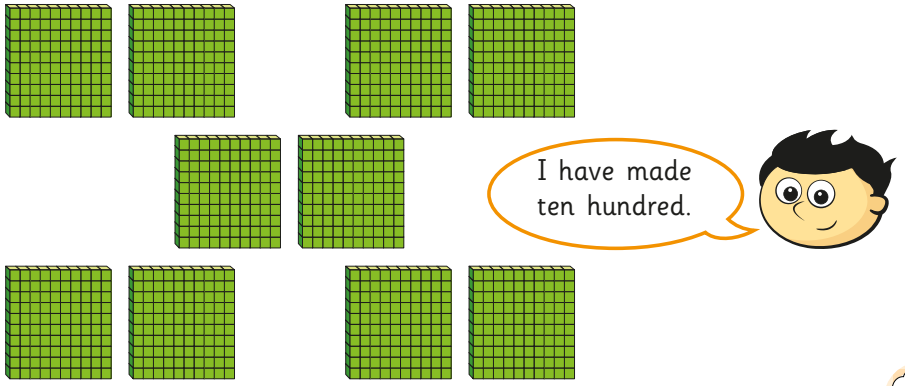

Jack makes this number.

Is Jack correct?

Write the number a different way.

6 Complete the number tracks.

200	300			600		

900		700		500	

© White Rose Maths 2019

4 What numbers are represented?

a)

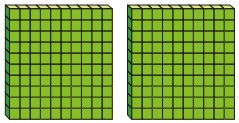

b)

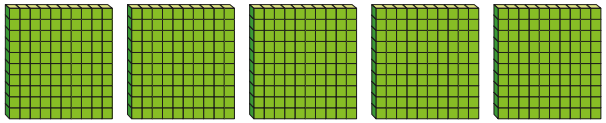

5

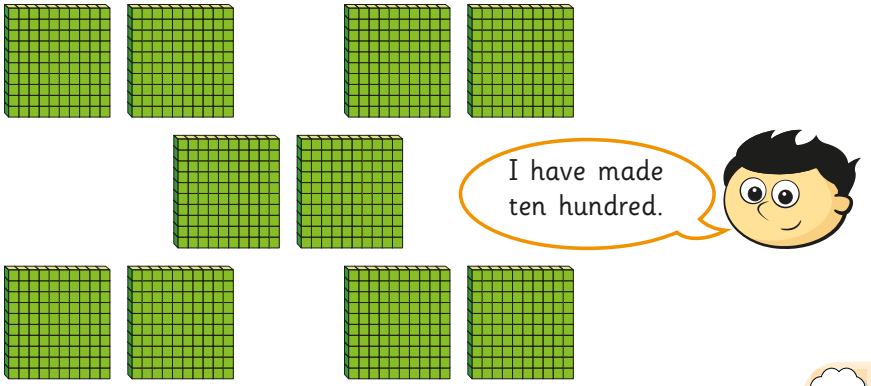

Jack makes this number.

Is Jack correct?

Write the number a different way.

6 Complete the number tracks.

200	300			600		

900		700		500	

7 Rosie starts from zero and counts up in 100s.

Which of these numbers will she say?

500	**50**	**900**	**70**
1,000	**100**	**99**	**10**

8

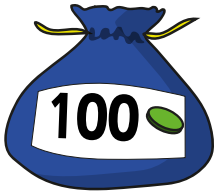

Amir needs 700 counters.

There are 100 counters in each bag.

Amir has 400 counters.

How many more bags of counters does he need?

How did you work this out? Talk to a partner.

9

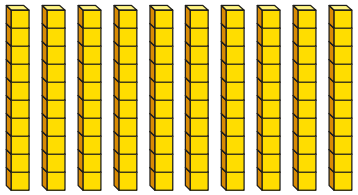

Is 100 represented here? Talk about it with a partner.

© White Rose Maths 2019